NTI DAY 7

READ YOUR READING BOOK And SIGN!

Parent Signature

_____

Name: _____

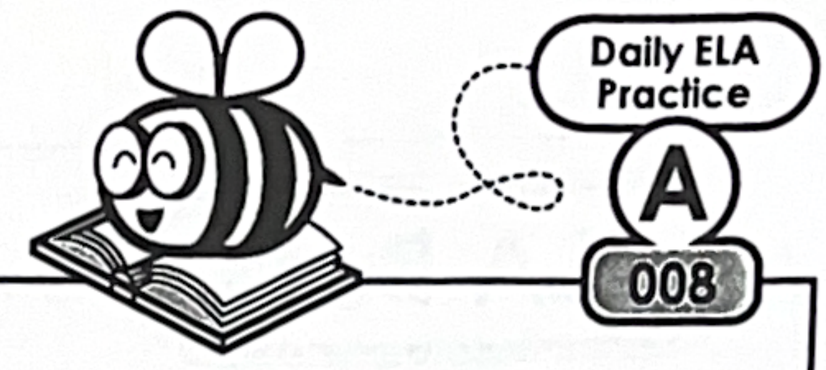

ELA Buzz

Color the word that has the *short a* sound.

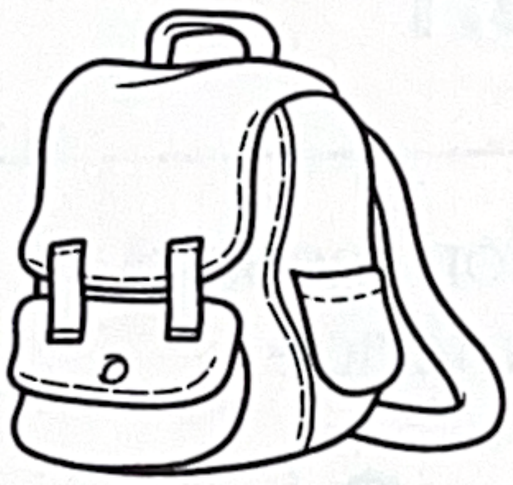

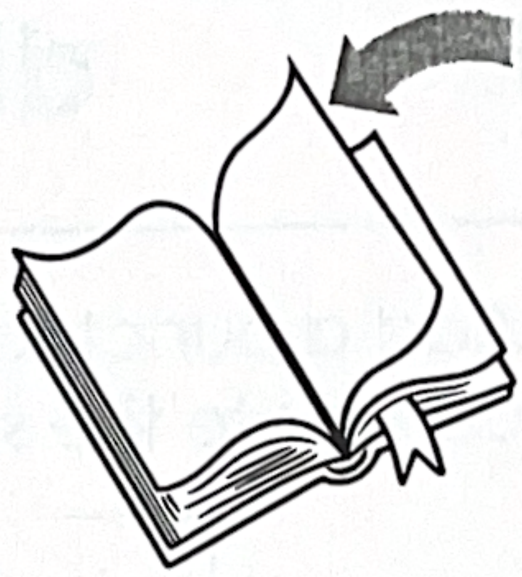

bag

page

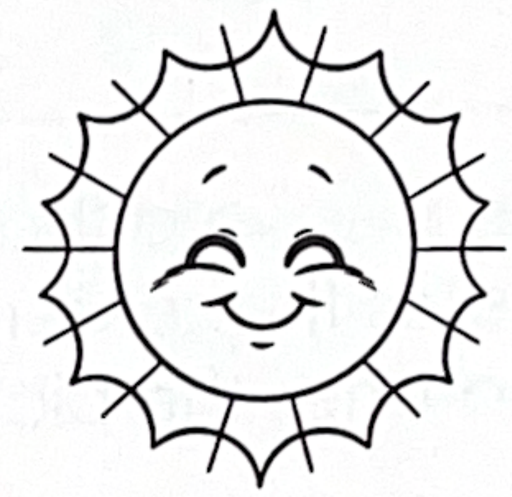

The word shown below has 3 sounds. Put the sounds in order to make the word.

n s u

_____ _____ _____

Write the words in order to make a complete sentence.

Mom book. reads the

_____

_____

Write whether each noun below is a *person*, *place*, *animal*, or *thing*.

library _____

Mom _____

pencil _____

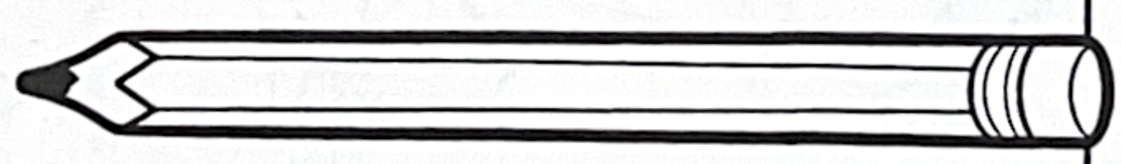

Name: _____

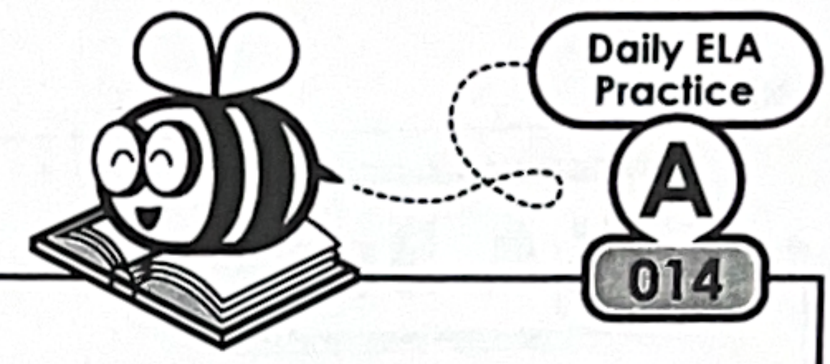

ELA Buzz

Circle the word that does not rhyme with the other two.

fish **hill** **dish**

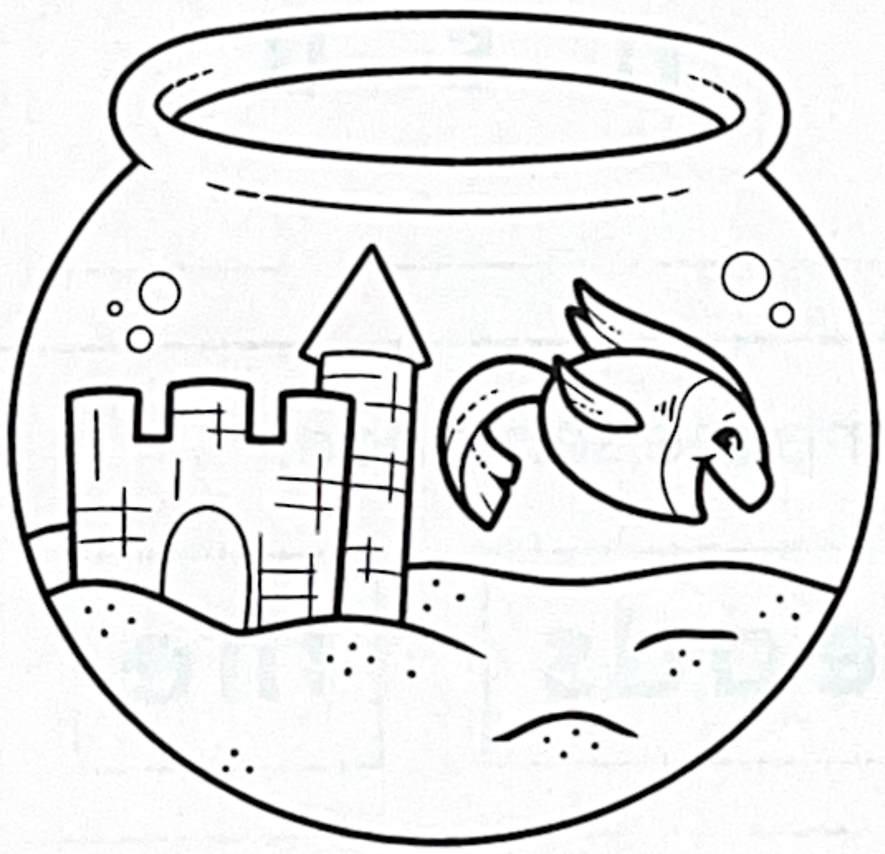

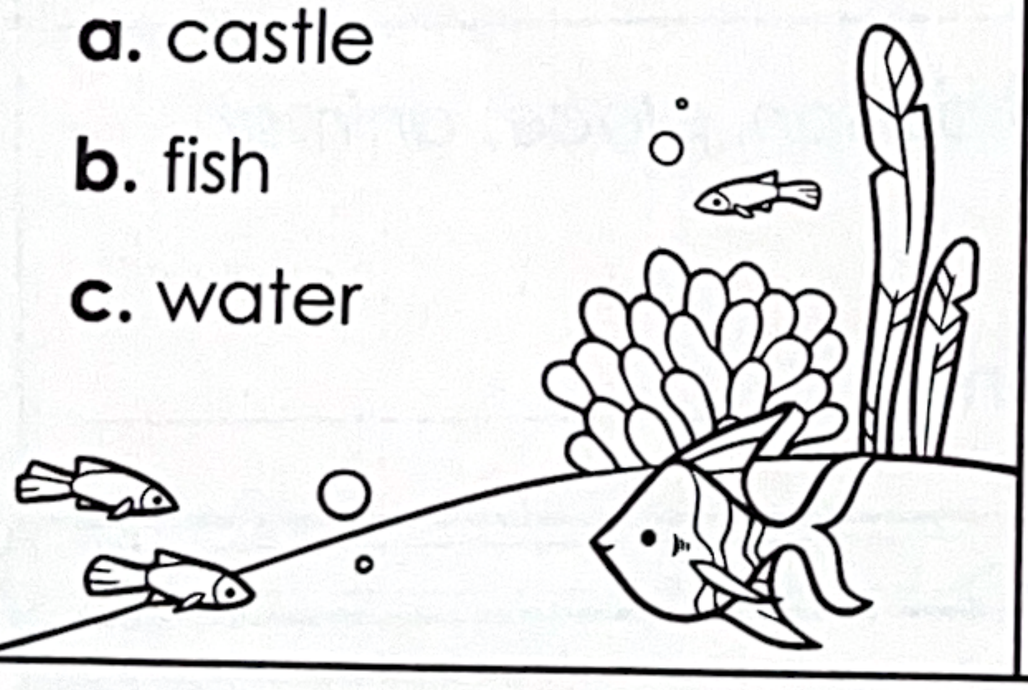

Choose the word that completes the sentence and matches the picture.

The _____ swims in the bowl.

a. castle

b. fish

c. water

Add a punctuation mark to complete the sentence.

.	!	?

Do you have any pets _____

What kind of sentence is this?

a. a statement

b. a question

c. an exclamation

A **plural noun** names more than one thing. Many nouns can be made plural by adding the letter ***s*** to the end. Write the plural forms of the nouns below.

bowl _____

cup _____

Name: _____

Daily Math Practice

A

091

Math Buzz

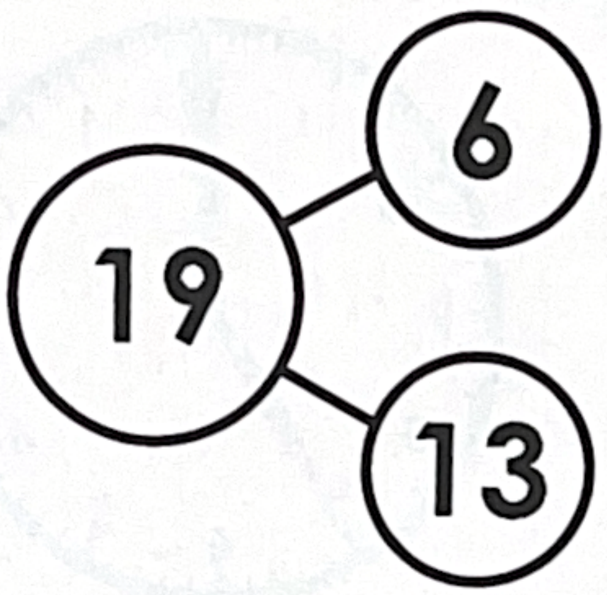

Write the fact family for the numbers in the number bond.

_____ + _____ = _____

_____ + _____ = _____

_____ − _____ = _____

_____ − _____ = _____

Write how many tens and ones make this number.

43	
tens	ones

Jade made 7 baskets.
Zion made 5 baskets.
How many baskets did they make in all?

?	
7	5

answer: _____ **baskets**

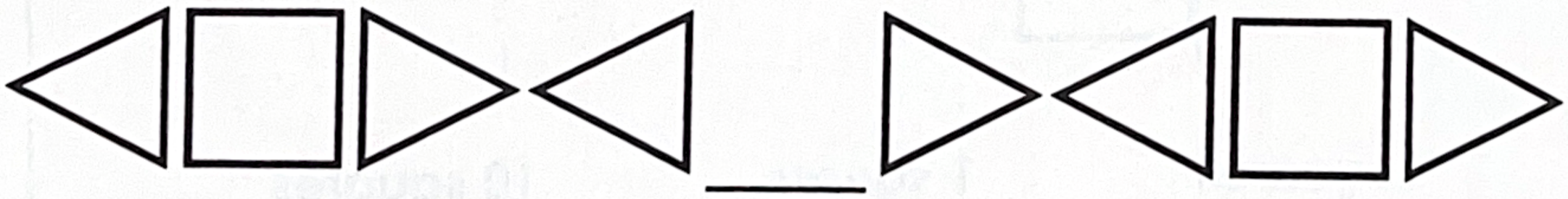

Fill in the missing shape.

Name: _____

Daily Math Practice

A

092

Math Buzz

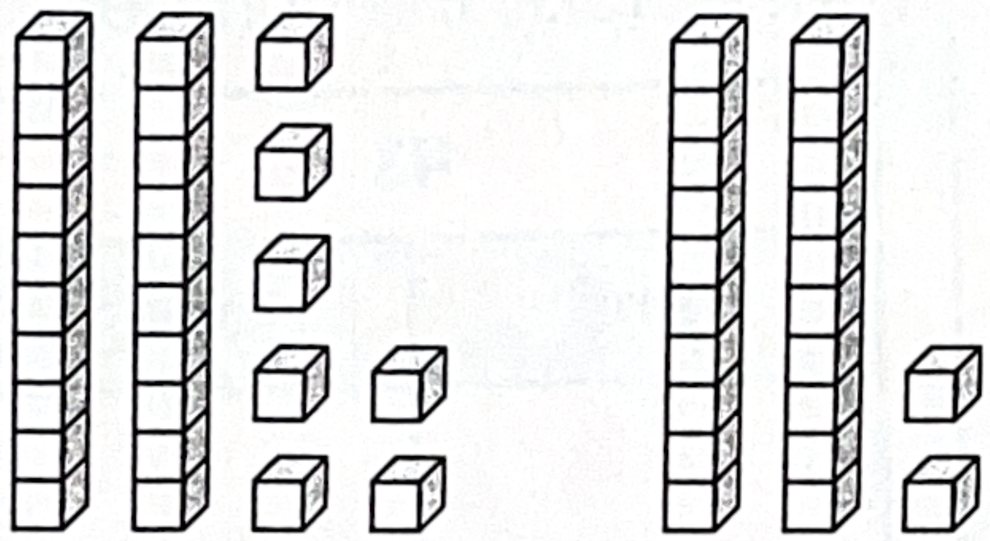

Compare.

_____ is greater than _____

_____ > _____

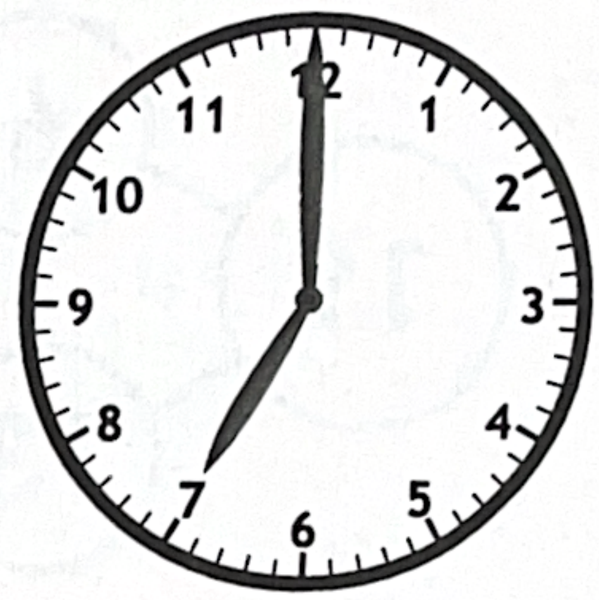

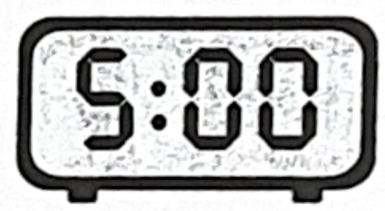

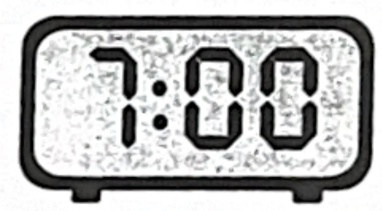

What time is shown on the clock?

Solve.

6 + 8 = _____

14 − 6 = _____

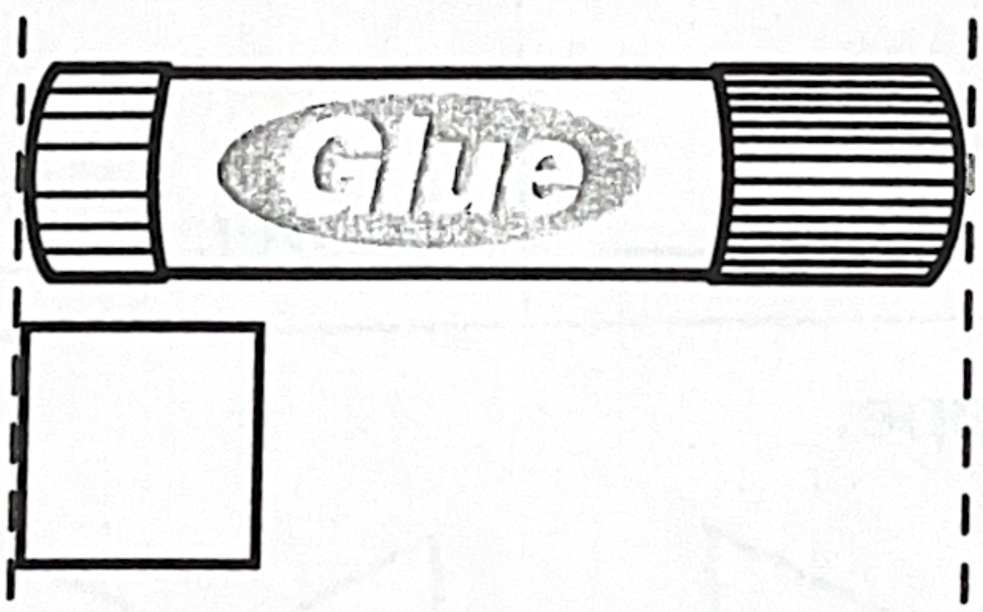

About how many squares long is the glue stick?

4 squares **1 square** **10 squares**

- SHOE DESIGN -

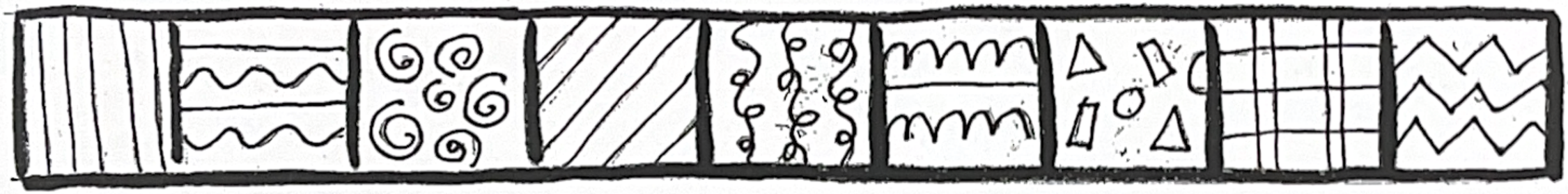

① Add a pattern to each shape.

②

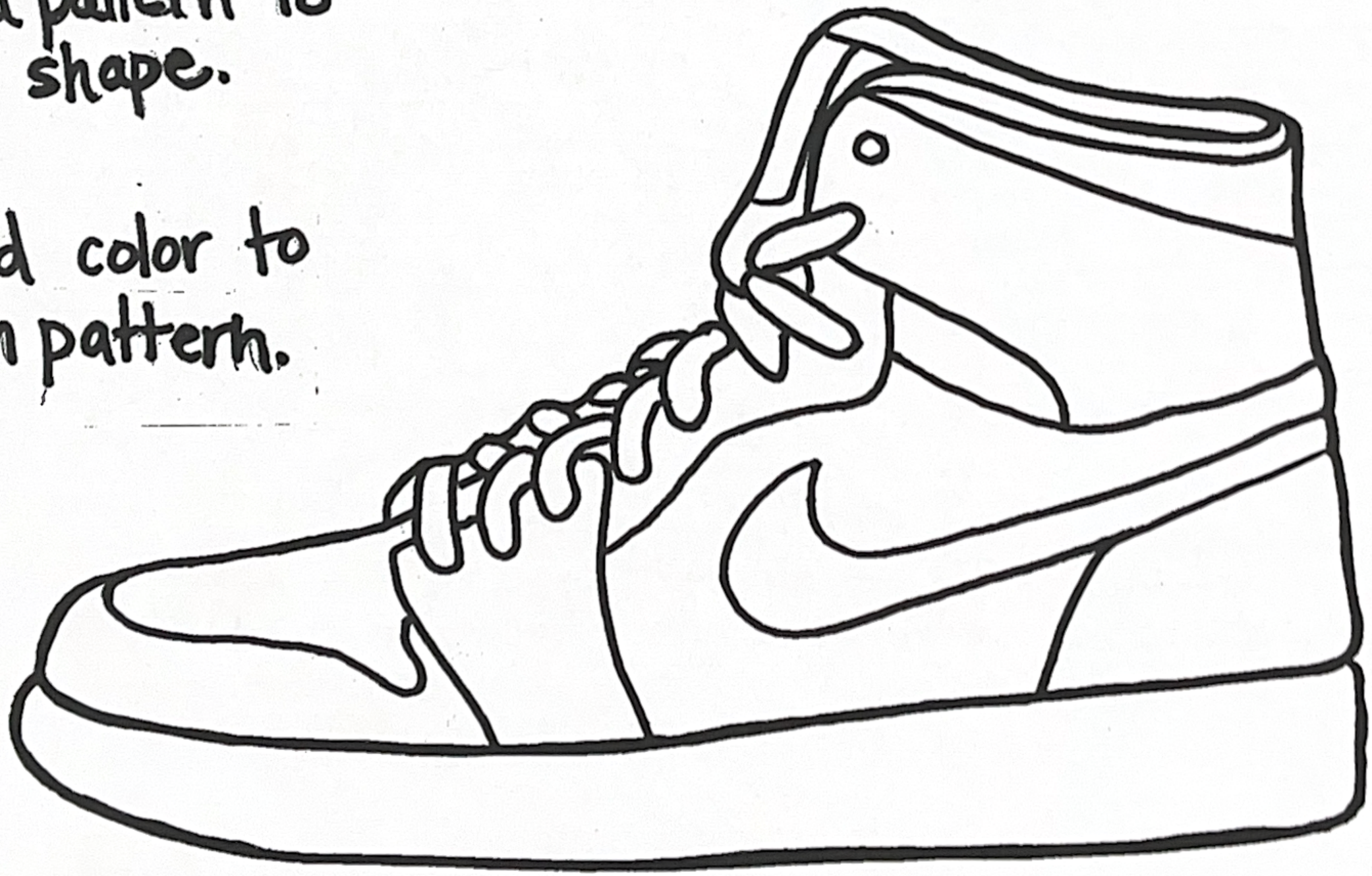

Add color to each pattern.