Math 5

Name: _____

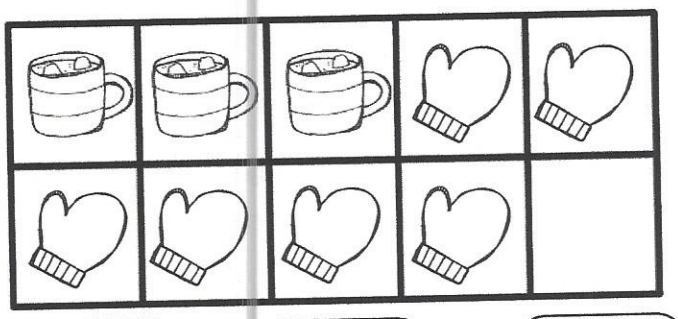

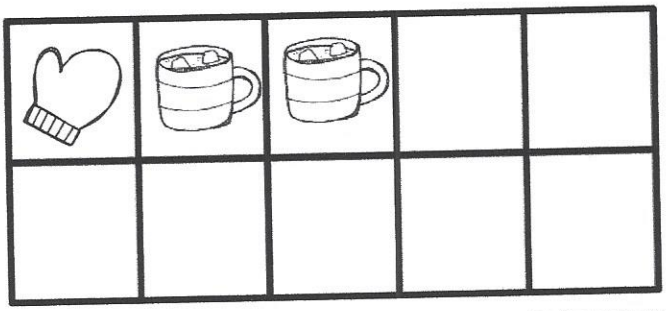

I can use a ten frame to write an addition sentence:

☐ + ☐ = ☐ ☐ + ☐ = ☐

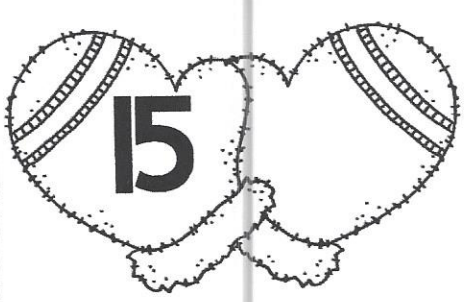

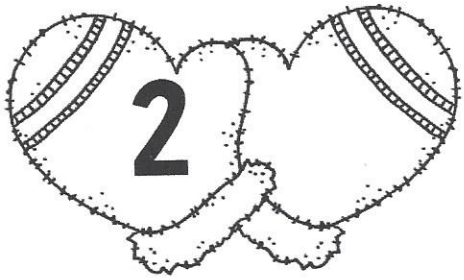

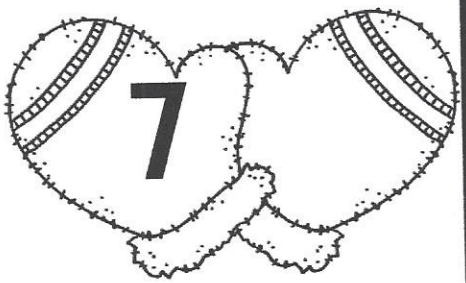

I can write the number that comes next:

I can count the objects and write how many of each:

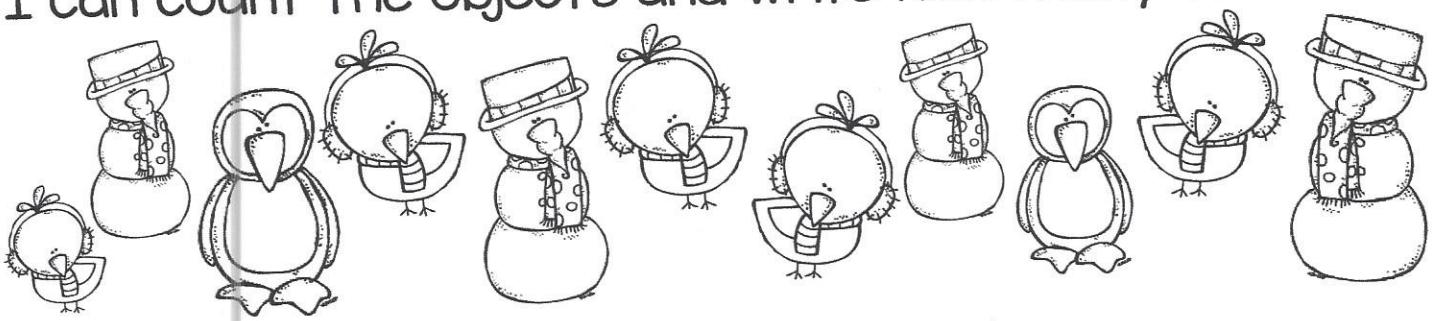

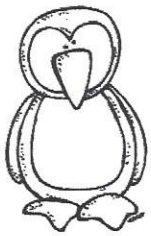

☐

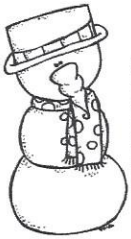

☐

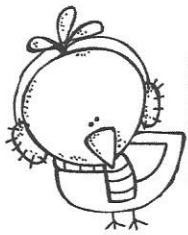

☐

I can circle the object that shows the <u>most</u>:

©Miss Kindergarten