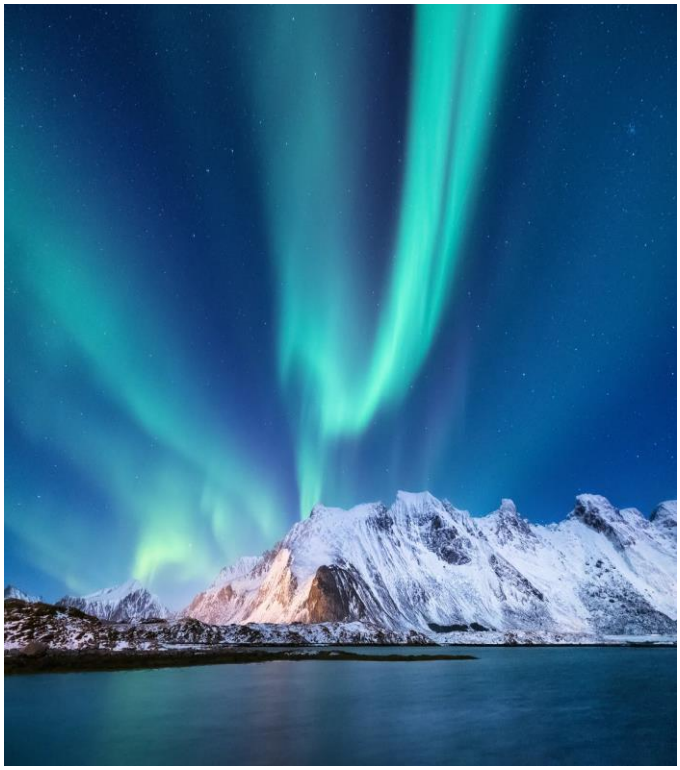

MATHEMATICS

Algebra III

NTI DAY 10

Please complete the attached assignment and turn in within 3 days of the NTI Day.

Coach Gilly

Luke.Gilly@pineville.kyschools.us

Solve each triangle. Round your answers to the nearest tenth.

1)

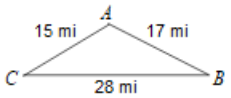

2)

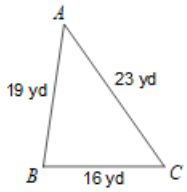

3)

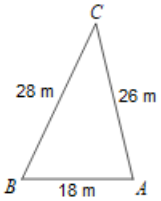

4)

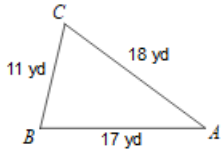

5)

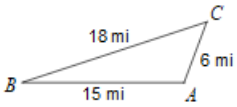

6)

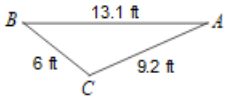

7)

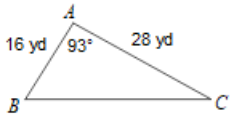

8)

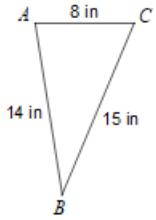

9)

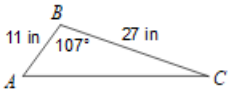

10)

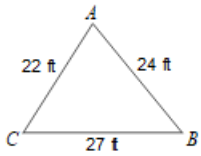